Student Name: _____ **Score:**

Area of Circle Worksheet

$$Area\ of\ circle = \pi r^2 sq.units$$

Find area of circles for the given radius. Round your answer to nearest tenth:

Problems	Work Space
Radius= 7 cm Area:_____	
Radius=4.5 m Area:_____	
Radius=9.1 ft Area:_____	
Radius=11 km Area:_____	
Radius=6.6 miles Area:_____	

Student Name: _____ **Score:**

Area of Circle Worksheet

Find the area of the following circles for the given diameters: (Give your answer in terms of π)

Diagram	Work Space
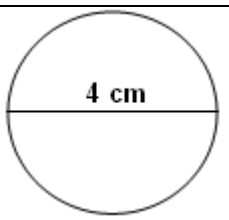 Area: _____	
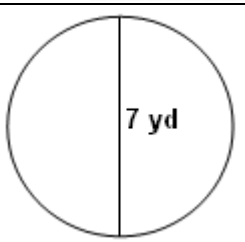 Area: _____	
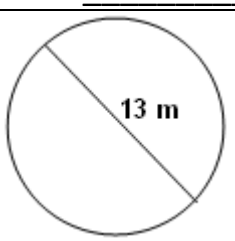 Area: _____	
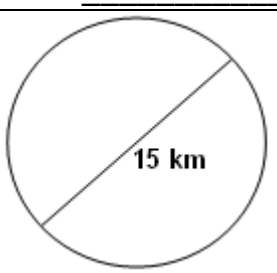 Area: _____	